Finding Percent of Number

Name:

Solve each problem. Round each answer to the nearest hundredth.

1) 30 is what percent of 69?

2) 33 is what percent of 82?

3) 17 is what percent of 58?

4) 37 is what percent of 45?

5) 48 is what percent of 94?

6) 39 is what percent of 99?

7) 10 is what percent of 67?

8) 14 is what percent of 64?

9) 11 is what percent of 96?

10) 17 is what percent of 48?

11) 11 is what percent of 60?

12) 22 is what percent of 76?

13) 17 is what percent of 89?

14) 21 is what percent of 47?

15) 11 is what percent of 100?

16) 19 is what percent of 100?

17) 45 is what percent of 67?

18) 32 is what percent of 55?

19) 17 is what percent of 49?

20) 21 is what percent of 40?

Answers

1. _____
2. _____
3. _____
4. _____
5. _____
6. _____
7. _____
8. _____
9. _____
10. _____
11. _____
12. _____
13. _____
14. _____
15. _____
16. _____
17. _____
18. _____
19. _____
20. _____

1-10	95	90	85	80	75	70	65	60	55	50
11-20	45	40	35	30	25	20	15	10	5	0

Finding Percent of Number

Name: **Answer Key**

Solve each problem. Round each answer to the nearest hundredth.

1) 30 is what percent of 69?

2) 33 is what percent of 82?

3) 17 is what percent of 58?

4) 37 is what percent of 45?

5) 48 is what percent of 94?

6) 39 is what percent of 99?

7) 10 is what percent of 67?

8) 14 is what percent of 64?

9) 11 is what percent of 96?

10) 17 is what percent of 48?

11) 11 is what percent of 60?

12) 22 is what percent of 76?

13) 17 is what percent of 89?

14) 21 is what percent of 47?

15) 11 is what percent of 100?

16) 19 is what percent of 100?

17) 45 is what percent of 67?

18) 32 is what percent of 55?

19) 17 is what percent of 49?

20) 21 is what percent of 40?

Answers

1. **43.48%**
2. **40.24%**
3. **29.31%**
4. **82.22%**
5. **51.06%**
6. **39.39%**
7. **14.93%**
8. **21.88%**
9. **11.46%**
10. **35.42%**
11. **18.33%**
12. **28.95%**
13. **19.1%**
14. **44.68%**
15. **11%**
16. **19%**
17. **67.16%**
18. **58.18%**
19. **34.69%**
20. **52.5%**

1-10	95	90	85	80	75	70	65	60	55	50
11-20	45	40	35	30	25	20	15	10	5	0

Finding Percent of Number

Name:

Solve each problem. Round each answer to the nearest hundredth.

11.46%	82.22%	39.39%	18.33%
14.93%	43.48%	21.88%	28.95%
51.06%	35.42%	29.31%	40.24%

1) 30 is what percent of 69?

2) 33 is what percent of 82?

3) 17 is what percent of 58?

4) 37 is what percent of 45?

5) 48 is what percent of 94?

6) 39 is what percent of 99?

7) 10 is what percent of 67?

8) 14 is what percent of 64?

9) 11 is what percent of 96?

10) 17 is what percent of 48?

11) 11 is what percent of 60?

12) 22 is what percent of 76?

Answers

1. _____
2. _____
3. _____
4. _____
5. _____
6. _____
7. _____
8. _____
9. _____
10. _____
11. _____
12. _____

1-10	92	83	75	67	58	50	42	33	25	17
11-12	8	0								

Finding Percent of Number Name:

Solve each problem. Round each answer to the nearest hundredth.

1) 47 is what percent of 50?

2) 42 is what percent of 71?

3) 14 is what percent of 29?

4) 26 is what percent of 51?

5) 27 is what percent of 37?

6) 31 is what percent of 95?

7) 43 is what percent of 70?

8) 30 is what percent of 92?

9) 29 is what percent of 75?

10) 28 is what percent of 68?

11) 50 is what percent of 80?

12) 16 is what percent of 21?

13) 38 is what percent of 70?

14) 36 is what percent of 82?

15) 45 is what percent of 47?

16) 50 is what percent of 55?

17) 49 is what percent of 63?

18) 12 is what percent of 28?

19) 37 is what percent of 37?

20) 41 is what percent of 73?

Answers

1. _____
2. _____
3. _____
4. _____
5. _____
6. _____
7. _____
8. _____
9. _____
10. _____
11. _____
12. _____
13. _____
14. _____
15. _____
16. _____
17. _____
18. _____
19. _____
20. _____

1-10	95	90	85	80	75	70	65	60	55	50
11-20	45	40	35	30	25	20	15	10	5	0

Finding Percent of Number

Name: **Answer Key**

Solve each problem. Round each answer to the nearest hundredth.

1) 47 is what percent of 50?

2) 42 is what percent of 71?

3) 14 is what percent of 29?

4) 26 is what percent of 51?

5) 27 is what percent of 37?

6) 31 is what percent of 95?

7) 43 is what percent of 70?

8) 30 is what percent of 92?

9) 29 is what percent of 75?

10) 28 is what percent of 68?

11) 50 is what percent of 80?

12) 16 is what percent of 21?

13) 38 is what percent of 70?

14) 36 is what percent of 82?

15) 45 is what percent of 47?

16) 50 is what percent of 55?

17) 49 is what percent of 63?

18) 12 is what percent of 28?

19) 37 is what percent of 37?

20) 41 is what percent of 73?

Answers

1. **94%**
2. **59.15%**
3. **48.28%**
4. **50.98%**
5. **72.97%**
6. **32.63%**
7. **61.43%**
8. **32.61%**
9. **38.67%**
10. **41.18%**
11. **62.5%**
12. **76.19%**
13. **54.29%**
14. **43.9%**
15. **95.74%**
16. **90.91%**
17. **77.78%**
18. **42.86%**
19. **100%**
20. **56.16%**

1-10	95	90	85	80	75	70	65	60	55	50
11-20	45	40	35	30	25	20	15	10	5	0

Finding Percent of Number

Name:

Solve each problem. Round each answer to the nearest hundredth.

76.19%	62.5%	50.98%	32.63%
94%	61.43%	41.18%	72.97%
59.15%	38.67%	48.28%	32.61%

1) 47 is what percent of 50?

2) 42 is what percent of 71?

3) 14 is what percent of 29?

4) 26 is what percent of 51?

5) 27 is what percent of 37?

6) 31 is what percent of 95?

7) 43 is what percent of 70?

8) 30 is what percent of 92?

9) 29 is what percent of 75?

10) 28 is what percent of 68?

11) 50 is what percent of 80?

12) 16 is what percent of 21?

Answers

1. _____
2. _____
3. _____
4. _____
5. _____
6. _____
7. _____
8. _____
9. _____
10. _____
11. _____
12. _____

1-10	92	83	75	67	58	50	42	33	25	17
11-12	8	0								

Finding Percent of Number

Name:

Solve each problem. Round each answer to the nearest hundredth.

1) 38 is what percent of 46?

2) 40 is what percent of 97?

3) 26 is what percent of 42?

4) 32 is what percent of 50?

5) 44 is what percent of 66?

6) 35 is what percent of 59?

7) 47 is what percent of 51?

8) 33 is what percent of 69?

9) 50 is what percent of 75?

10) 48 is what percent of 56?

11) 40 is what percent of 45?

12) 32 is what percent of 54?

13) 36 is what percent of 79?

14) 41 is what percent of 41?

15) 36 is what percent of 40?

16) 40 is what percent of 86?

17) 31 is what percent of 36?

18) 48 is what percent of 74?

19) 28 is what percent of 94?

20) 10 is what percent of 55?

Answers

1. _____
2. _____
3. _____
4. _____
5. _____
6. _____
7. _____
8. _____
9. _____
10. _____
11. _____
12. _____
13. _____
14. _____
15. _____
16. _____
17. _____
18. _____
19. _____
20. _____

1-10	95	90	85	80	75	70	65	60	55	50
11-20	45	40	35	30	25	20	15	10	5	0

Finding Percent of Number

Name: **Answer Key**

Solve each problem. Round each answer to the nearest hundredth.

1) 38 is what percent of 46?

2) 40 is what percent of 97?

3) 26 is what percent of 42?

4) 32 is what percent of 50?

5) 44 is what percent of 66?

6) 35 is what percent of 59?

7) 47 is what percent of 51?

8) 33 is what percent of 69?

9) 50 is what percent of 75?

10) 48 is what percent of 56?

11) 40 is what percent of 45?

12) 32 is what percent of 54?

13) 36 is what percent of 79?

14) 41 is what percent of 41?

15) 36 is what percent of 40?

16) 40 is what percent of 86?

17) 31 is what percent of 36?

18) 48 is what percent of 74?

19) 28 is what percent of 94?

20) 10 is what percent of 55?

Answers

1. **82.61%**
2. **41.24%**
3. **61.9%**
4. **64%**
5. **66.67%**
6. **59.32%**
7. **92.16%**
8. **47.83%**
9. **66.67%**
10. **85.71%**
11. **88.89%**
12. **59.26%**
13. **45.57%**
14. **100%**
15. **90%**
16. **46.51%**
17. **86.11%**
18. **64.86%**
19. **29.79%**
20. **18.18%**

1-10	95	90	85	80	75	70	65	60	55	50
11-20	45	40	35	30	25	20	15	10	5	0

Finding Percent of Number

Name:

Solve each problem. Round each answer to the nearest hundredth.

88.89%	85.71%	92.16%	66.67%
59.26%	41.24%	64%	61.9%
66.67%	82.61%	47.83%	59.32%

1) 38 is what percent of 46?

2) 40 is what percent of 97?

3) 26 is what percent of 42?

4) 32 is what percent of 50?

5) 44 is what percent of 66?

6) 35 is what percent of 59?

7) 47 is what percent of 51?

8) 33 is what percent of 69?

9) 50 is what percent of 75?

10) 48 is what percent of 56?

11) 40 is what percent of 45?

12) 32 is what percent of 54?

Answers

1. _____
2. _____
3. _____
4. _____
5. _____
6. _____
7. _____
8. _____
9. _____
10. _____
11. _____
12. _____

1-10	92	83	75	67	58	50	42	33	25	17
11-12	8	0								

Finding Percent of Number

Name:

Solve each problem. Round each answer to the nearest hundredth.

1) 28 is what percent of 55?

2) 43 is what percent of 86?

3) 20 is what percent of 71?

4) 38 is what percent of 92?

5) 45 is what percent of 81?

6) 41 is what percent of 59?

7) 17 is what percent of 26?

8) 28 is what percent of 33?

9) 42 is what percent of 89?

10) 20 is what percent of 32?

11) 12 is what percent of 60?

12) 41 is what percent of 76?

13) 18 is what percent of 70?

14) 38 is what percent of 41?

15) 17 is what percent of 26?

16) 37 is what percent of 78?

17) 27 is what percent of 58?

18) 28 is what percent of 70?

19) 44 is what percent of 96?

20) 11 is what percent of 62?

Answers

1. _____
2. _____
3. _____
4. _____
5. _____
6. _____
7. _____
8. _____
9. _____
10. _____
11. _____
12. _____
13. _____
14. _____
15. _____
16. _____
17. _____
18. _____
19. _____
20. _____

1-10	95	90	85	80	75	70	65	60	55	50
11-20	45	40	35	30	25	20	15	10	5	0

Finding Percent of Number

Name: **Answer Key**

Solve each problem. Round each answer to the nearest hundredth.

1) 28 is what percent of 55?

2) 43 is what percent of 86?

3) 20 is what percent of 71?

4) 38 is what percent of 92?

5) 45 is what percent of 81?

6) 41 is what percent of 59?

7) 17 is what percent of 26?

8) 28 is what percent of 33?

9) 42 is what percent of 89?

10) 20 is what percent of 32?

11) 12 is what percent of 60?

12) 41 is what percent of 76?

13) 18 is what percent of 70?

14) 38 is what percent of 41?

15) 17 is what percent of 26?

16) 37 is what percent of 78?

17) 27 is what percent of 58?

18) 28 is what percent of 70?

19) 44 is what percent of 96?

20) 11 is what percent of 62?

Answers

1. **50.91%**
2. **50%**
3. **28.17%**
4. **41.3%**
5. **55.56%**
6. **69.49%**
7. **65.38%**
8. **84.85%**
9. **47.19%**
10. **62.5%**
11. **20%**
12. **53.95%**
13. **25.71%**
14. **92.68%**
15. **65.38%**
16. **47.44%**
17. **46.55%**
18. **40%**
19. **45.83%**
20. **17.74%**

1-10	95	90	85	80	75	70	65	60	55	50
11-20	45	40	35	30	25	20	15	10	5	0

Finding Percent of Number

Name:

Solve each problem. Round each answer to the nearest hundredth.

69.49%	47.19%	84.85%	20%
50.91%	28.17%	55.56%	50%
65.38%	62.5%	53.95%	41.3%

1) 28 is what percent of 55?

2) 43 is what percent of 86?

3) 20 is what percent of 71?

4) 38 is what percent of 92?

5) 45 is what percent of 81?

6) 41 is what percent of 59?

7) 17 is what percent of 26?

8) 28 is what percent of 33?

9) 42 is what percent of 89?

10) 20 is what percent of 32?

11) 12 is what percent of 60?

12) 41 is what percent of 76?

Answers

1. _____
2. _____
3. _____
4. _____
5. _____
6. _____
7. _____
8. _____
9. _____
10. _____
11. _____
12. _____

1-10	92	83	75	67	58	50	42	33	25	17
11-12	8	0								

Finding Percent of Number

Name:

Solve each problem. Round each answer to the nearest hundredth.

1) 49 is what percent of 97?

2) 38 is what percent of 43?

3) 40 is what percent of 64?

4) 33 is what percent of 59?

5) 21 is what percent of 65?

6) 33 is what percent of 35?

7) 48 is what percent of 74?

8) 43 is what percent of 92?

9) 48 is what percent of 71?

10) 38 is what percent of 72?

11) 34 is what percent of 80?

12) 23 is what percent of 70?

13) 34 is what percent of 46?

14) 32 is what percent of 43?

15) 17 is what percent of 72?

16) 42 is what percent of 99?

17) 26 is what percent of 80?

18) 38 is what percent of 67?

19) 49 is what percent of 58?

20) 50 is what percent of 98?

Answers

1. _____
2. _____
3. _____
4. _____
5. _____
6. _____
7. _____
8. _____
9. _____
10. _____
11. _____
12. _____
13. _____
14. _____
15. _____
16. _____
17. _____
18. _____
19. _____
20. _____

1-10	95	90	85	80	75	70	65	60	55	50
11-20	45	40	35	30	25	20	15	10	5	0

Finding Percent of Number

Name: **Answer Key**

Solve each problem. Round each answer to the nearest hundredth.

1) 49 is what percent of 97?

2) 38 is what percent of 43?

3) 40 is what percent of 64?

4) 33 is what percent of 59?

5) 21 is what percent of 65?

6) 33 is what percent of 35?

7) 48 is what percent of 74?

8) 43 is what percent of 92?

9) 48 is what percent of 71?

10) 38 is what percent of 72?

11) 34 is what percent of 80?

12) 23 is what percent of 70?

13) 34 is what percent of 46?

14) 32 is what percent of 43?

15) 17 is what percent of 72?

16) 42 is what percent of 99?

17) 26 is what percent of 80?

18) 38 is what percent of 67?

19) 49 is what percent of 58?

20) 50 is what percent of 98?

Answers

1. **50.52%**
2. **88.37%**
3. **62.5%**
4. **55.93%**
5. **32.31%**
6. **94.29%**
7. **64.86%**
8. **46.74%**
9. **67.61%**
10. **52.78%**
11. **42.5%**
12. **32.86%**
13. **73.91%**
14. **74.42%**
15. **23.61%**
16. **42.42%**
17. **32.5%**
18. **56.72%**
19. **84.48%**
20. **51.02%**

1-10	95	90	85	80	75	70	65	60	55	50
11-20	45	40	35	30	25	20	15	10	5	0

Finding Percent of Number

Name:

Solve each problem. Round each answer to the nearest hundredth.

32.86%	62.5%	50.52%	88.37%
55.93%	32.31%	46.74%	94.29%
67.61%	52.78%	42.5%	64.86%

1) 49 is what percent of 97?

2) 38 is what percent of 43?

3) 40 is what percent of 64?

4) 33 is what percent of 59?

5) 21 is what percent of 65?

6) 33 is what percent of 35?

7) 48 is what percent of 74?

8) 43 is what percent of 92?

9) 48 is what percent of 71?

10) 38 is what percent of 72?

11) 34 is what percent of 80?

12) 23 is what percent of 70?

Answers

1. _____
2. _____
3. _____
4. _____
5. _____
6. _____
7. _____
8. _____
9. _____
10. _____
11. _____
12. _____

1-10	92	83	75	67	58	50	42	33	25	17
11-12	8	0								

Finding Percent of Number

Name:

Solve each problem. Round each answer to the nearest hundredth.

1) 12 is what percent of 88?

2) 28 is what percent of 80?

3) 34 is what percent of 81?

4) 20 is what percent of 65?

5) 29 is what percent of 62?

6) 50 is what percent of 89?

7) 12 is what percent of 41?

8) 50 is what percent of 76?

9) 16 is what percent of 72?

10) 11 is what percent of 25?

11) 29 is what percent of 78?

12) 26 is what percent of 40?

13) 49 is what percent of 96?

14) 38 is what percent of 76?

15) 21 is what percent of 39?

16) 23 is what percent of 26?

17) 43 is what percent of 59?

18) 49 is what percent of 94?

19) 13 is what percent of 42?

20) 37 is what percent of 94?

Answers

1. _____
2. _____
3. _____
4. _____
5. _____
6. _____
7. _____
8. _____
9. _____
10. _____
11. _____
12. _____
13. _____
14. _____
15. _____
16. _____
17. _____
18. _____
19. _____
20. _____

1-10	95	90	85	80	75	70	65	60	55	50
11-20	45	40	35	30	25	20	15	10	5	0

Finding Percent of Number

Name: **Answer Key**

Solve each problem. Round each answer to the nearest hundredth.

1) 12 is what percent of 88?

2) 28 is what percent of 80?

3) 34 is what percent of 81?

4) 20 is what percent of 65?

5) 29 is what percent of 62?

6) 50 is what percent of 89?

7) 12 is what percent of 41?

8) 50 is what percent of 76?

9) 16 is what percent of 72?

10) 11 is what percent of 25?

11) 29 is what percent of 78?

12) 26 is what percent of 40?

13) 49 is what percent of 96?

14) 38 is what percent of 76?

15) 21 is what percent of 39?

16) 23 is what percent of 26?

17) 43 is what percent of 59?

18) 49 is what percent of 94?

19) 13 is what percent of 42?

20) 37 is what percent of 94?

Answers

1. **13.64%**
2. **35%**
3. **41.98%**
4. **30.77%**
5. **46.77%**
6. **56.18%**
7. **29.27%**
8. **65.79%**
9. **22.22%**
10. **44%**
11. **37.18%**
12. **65%**
13. **51.04%**
14. **50%**
15. **53.85%**
16. **88.46%**
17. **72.88%**
18. **52.13%**
19. **30.95%**
20. **39.36%**

1-10	95	90	85	80	75	70	65	60	55	50
11-20	45	40	35	30	25	20	15	10	5	0

Finding Percent of Number

Name:

Solve each problem. Round each answer to the nearest hundredth.

13.64%	65%	65.79%	41.98%
44%	22.22%	30.77%	56.18%
46.77%	35%	37.18%	29.27%

1) 12 is what percent of 88?

2) 28 is what percent of 80?

3) 34 is what percent of 81?

4) 20 is what percent of 65?

5) 29 is what percent of 62?

6) 50 is what percent of 89?

7) 12 is what percent of 41?

8) 50 is what percent of 76?

9) 16 is what percent of 72?

10) 11 is what percent of 25?

11) 29 is what percent of 78?

12) 26 is what percent of 40?

Answers

1. _____
2. _____
3. _____
4. _____
5. _____
6. _____
7. _____
8. _____
9. _____
10. _____
11. _____
12. _____

1-10	92	83	75	67	58	50	42	33	25	17
11-12	8	0								

Finding Percent of Number

Name:

Solve each problem. Round each answer to the nearest hundredth.

1) 18 is what percent of 45?

2) 22 is what percent of 37?

3) 28 is what percent of 74?

4) 23 is what percent of 95?

5) 43 is what percent of 67?

6) 10 is what percent of 86?

7) 16 is what percent of 71?

8) 43 is what percent of 71?

9) 35 is what percent of 54?

10) 37 is what percent of 46?

11) 41 is what percent of 76?

12) 27 is what percent of 64?

13) 16 is what percent of 82?

14) 12 is what percent of 24?

15) 19 is what percent of 69?

16) 45 is what percent of 87?

17) 44 is what percent of 60?

18) 32 is what percent of 33?

19) 17 is what percent of 99?

20) 49 is what percent of 94?

Answers

1. _____
2. _____
3. _____
4. _____
5. _____
6. _____
7. _____
8. _____
9. _____
10. _____
11. _____
12. _____
13. _____
14. _____
15. _____
16. _____
17. _____
18. _____
19. _____
20. _____

1-10	95	90	85	80	75	70	65	60	55	50
11-20	45	40	35	30	25	20	15	10	5	0

Finding Percent of Number

Name: **Answer Key**

Solve each problem. Round each answer to the nearest hundredth.

1) 18 is what percent of 45?

2) 22 is what percent of 37?

3) 28 is what percent of 74?

4) 23 is what percent of 95?

5) 43 is what percent of 67?

6) 10 is what percent of 86?

7) 16 is what percent of 71?

8) 43 is what percent of 71?

9) 35 is what percent of 54?

10) 37 is what percent of 46?

11) 41 is what percent of 76?

12) 27 is what percent of 64?

13) 16 is what percent of 82?

14) 12 is what percent of 24?

15) 19 is what percent of 69?

16) 45 is what percent of 87?

17) 44 is what percent of 60?

18) 32 is what percent of 33?

19) 17 is what percent of 99?

20) 49 is what percent of 94?

Answers

1. **40%**
2. **59.46%**
3. **37.84%**
4. **24.21%**
5. **64.18%**
6. **11.63%**
7. **22.54%**
8. **60.56%**
9. **64.81%**
10. **80.43%**
11. **53.95%**
12. **42.19%**
13. **19.51%**
14. **50%**
15. **27.54%**
16. **51.72%**
17. **73.33%**
18. **96.97%**
19. **17.17%**
20. **52.13%**

1-10	95	90	85	80	75	70	65	60	55	50
11-20	45	40	35	30	25	20	15	10	5	0

Finding Percent of Number Name:

Solve each problem. Round each answer to the nearest hundredth.

59.46%	24.21%	64.18%	42.19%
53.95%	40%	37.84%	80.43%
11.63%	22.54%	64.81%	60.56%

1) 18 is what percent of 45?

2) 22 is what percent of 37?

3) 28 is what percent of 74?

4) 23 is what percent of 95?

5) 43 is what percent of 67?

6) 10 is what percent of 86?

7) 16 is what percent of 71?

8) 43 is what percent of 71?

9) 35 is what percent of 54?

10) 37 is what percent of 46?

11) 41 is what percent of 76?

12) 27 is what percent of 64?

Answers

1. _____
2. _____
3. _____
4. _____
5. _____
6. _____
7. _____
8. _____
9. _____
10. _____
11. _____
12. _____

1-10	92	83	75	67	58	50	42	33	25	17
11-12	8	0								

Finding Percent of Number

Name:

Solve each problem. Round each answer to the nearest hundredth.

1) 27 is what percent of 99?

2) 11 is what percent of 76?

3) 22 is what percent of 42?

4) 28 is what percent of 50?

5) 44 is what percent of 49?

6) 50 is what percent of 96?

7) 48 is what percent of 92?

8) 23 is what percent of 74?

9) 36 is what percent of 67?

10) 42 is what percent of 66?

11) 45 is what percent of 49?

12) 43 is what percent of 55?

13) 13 is what percent of 67?

14) 39 is what percent of 97?

15) 28 is what percent of 59?

16) 28 is what percent of 81?

17) 33 is what percent of 83?

18) 27 is what percent of 47?

19) 23 is what percent of 42?

20) 10 is what percent of 60?

Answers

1. _____
2. _____
3. _____
4. _____
5. _____
6. _____
7. _____
8. _____
9. _____
10. _____
11. _____
12. _____
13. _____
14. _____
15. _____
16. _____
17. _____
18. _____
19. _____
20. _____

1-10	95	90	85	80	75	70	65	60	55	50
11-20	45	40	35	30	25	20	15	10	5	0

Finding Percent of Number

Name: **Answer Key**

Solve each problem. Round each answer to the nearest hundredth.

1) 27 is what percent of 99?

2) 11 is what percent of 76?

3) 22 is what percent of 42?

4) 28 is what percent of 50?

5) 44 is what percent of 49?

6) 50 is what percent of 96?

7) 48 is what percent of 92?

8) 23 is what percent of 74?

9) 36 is what percent of 67?

10) 42 is what percent of 66?

11) 45 is what percent of 49?

12) 43 is what percent of 55?

13) 13 is what percent of 67?

14) 39 is what percent of 97?

15) 28 is what percent of 59?

16) 28 is what percent of 81?

17) 33 is what percent of 83?

18) 27 is what percent of 47?

19) 23 is what percent of 42?

20) 10 is what percent of 60?

Answers

1. **27.27%**
2. **14.47%**
3. **52.38%**
4. **56%**
5. **89.8%**
6. **52.08%**
7. **52.17%**
8. **31.08%**
9. **53.73%**
10. **63.64%**
11. **91.84%**
12. **78.18%**
13. **19.4%**
14. **40.21%**
15. **47.46%**
16. **34.57%**
17. **39.76%**
18. **57.45%**
19. **54.76%**
20. **16.67%**

1-10	95	90	85	80	75	70	65	60	55	50
11-20	45	40	35	30	25	20	15	10	5	0

Finding Percent of Number

Name:

Solve each problem. Round each answer to the nearest hundredth.

52.17%	63.64%	31.08%	89.8%
14.47%	27.27%	52.38%	91.84%
56%	78.18%	52.08%	53.73%

1) 27 is what percent of 99?

2) 11 is what percent of 76?

3) 22 is what percent of 42?

4) 28 is what percent of 50?

5) 44 is what percent of 49?

6) 50 is what percent of 96?

7) 48 is what percent of 92?

8) 23 is what percent of 74?

9) 36 is what percent of 67?

10) 42 is what percent of 66?

11) 45 is what percent of 49?

12) 43 is what percent of 55?

Answers

1. _____
2. _____
3. _____
4. _____
5. _____
6. _____
7. _____
8. _____
9. _____
10. _____
11. _____
12. _____

1-10	92	83	75	67	58	50	42	33	25	17
11-12	8	0								

Finding Percent of Number

Name:

Solve each problem. Round each answer to the nearest hundredth.

1) 20 is what percent of 56?

2) 43 is what percent of 52?

3) 36 is what percent of 47?

4) 38 is what percent of 81?

5) 30 is what percent of 96?

6) 45 is what percent of 89?

7) 37 is what percent of 75?

8) 40 is what percent of 59?

9) 33 is what percent of 38?

10) 10 is what percent of 44?

11) 14 is what percent of 53?

12) 37 is what percent of 60?

13) 21 is what percent of 78?

14) 33 is what percent of 79?

15) 26 is what percent of 43?

16) 24 is what percent of 27?

17) 43 is what percent of 53?

18) 15 is what percent of 32?

19) 42 is what percent of 96?

20) 19 is what percent of 29?

Answers

1. _____
2. _____
3. _____
4. _____
5. _____
6. _____
7. _____
8. _____
9. _____
10. _____
11. _____
12. _____
13. _____
14. _____
15. _____
16. _____
17. _____
18. _____
19. _____
20. _____

1-10	95	90	85	80	75	70	65	60	55	50
11-20	45	40	35	30	25	20	15	10	5	0

Finding Percent of Number

Name: **Answer Key**

Solve each problem. Round each answer to the nearest hundredth.

1) 20 is what percent of 56?

2) 43 is what percent of 52?

3) 36 is what percent of 47?

4) 38 is what percent of 81?

5) 30 is what percent of 96?

6) 45 is what percent of 89?

7) 37 is what percent of 75?

8) 40 is what percent of 59?

9) 33 is what percent of 38?

10) 10 is what percent of 44?

11) 14 is what percent of 53?

12) 37 is what percent of 60?

13) 21 is what percent of 78?

14) 33 is what percent of 79?

15) 26 is what percent of 43?

16) 24 is what percent of 27?

17) 43 is what percent of 53?

18) 15 is what percent of 32?

19) 42 is what percent of 96?

20) 19 is what percent of 29?

Answers

1. **35.71%**
2. **82.69%**
3. **76.6%**
4. **46.91%**
5. **31.25%**
6. **50.56%**
7. **49.33%**
8. **67.8%**
9. **86.84%**
10. **22.73%**
11. **26.42%**
12. **61.67%**
13. **26.92%**
14. **41.77%**
15. **60.47%**
16. **88.89%**
17. **81.13%**
18. **46.88%**
19. **43.75%**
20. **65.52%**

1-10	95	90	85	80	75	70	65	60	55	50
11-20	45	40	35	30	25	20	15	10	5	0

Finding Percent of Number

Name:

Solve each problem. Round each answer to the nearest hundredth.

67.8%	46.91%	22.73%	49.33%
26.42%	82.69%	35.71%	50.56%
76.6%	31.25%	61.67%	86.84%

1) 20 is what percent of 56?

2) 43 is what percent of 52?

3) 36 is what percent of 47?

4) 38 is what percent of 81?

5) 30 is what percent of 96?

6) 45 is what percent of 89?

7) 37 is what percent of 75?

8) 40 is what percent of 59?

9) 33 is what percent of 38?

10) 10 is what percent of 44?

11) 14 is what percent of 53?

12) 37 is what percent of 60?

Answers

1. _____
2. _____
3. _____
4. _____
5. _____
6. _____
7. _____
8. _____
9. _____
10. _____
11. _____
12. _____

1-10	92	83	75	67	58	50	42	33	25	17
11-12	8	0								

Finding Percent of Number

Name:

Solve each problem. Round each answer to the nearest hundredth.

1) 28 is what percent of 96?

2) 10 is what percent of 43?

3) 25 is what percent of 32?

4) 16 is what percent of 28?

5) 16 is what percent of 45?

6) 36 is what percent of 75?

7) 50 is what percent of 57?

8) 21 is what percent of 44?

9) 39 is what percent of 83?

10) 26 is what percent of 62?

11) 31 is what percent of 82?

12) 34 is what percent of 38?

13) 13 is what percent of 77?

14) 21 is what percent of 36?

15) 26 is what percent of 48?

16) 26 is what percent of 27?

17) 46 is what percent of 66?

18) 40 is what percent of 84?

19) 31 is what percent of 98?

20) 14 is what percent of 90?

Answers

1. _____
2. _____
3. _____
4. _____
5. _____
6. _____
7. _____
8. _____
9. _____
10. _____
11. _____
12. _____
13. _____
14. _____
15. _____
16. _____
17. _____
18. _____
19. _____
20. _____

1-10	95	90	85	80	75	70	65	60	55	50
11-20	45	40	35	30	25	20	15	10	5	0

Finding Percent of Number

Name: **Answer Key**

Solve each problem. Round each answer to the nearest hundredth.

1) 28 is what percent of 96?

2) 10 is what percent of 43?

3) 25 is what percent of 32?

4) 16 is what percent of 28?

5) 16 is what percent of 45?

6) 36 is what percent of 75?

7) 50 is what percent of 57?

8) 21 is what percent of 44?

9) 39 is what percent of 83?

10) 26 is what percent of 62?

11) 31 is what percent of 82?

12) 34 is what percent of 38?

13) 13 is what percent of 77?

14) 21 is what percent of 36?

15) 26 is what percent of 48?

16) 26 is what percent of 27?

17) 46 is what percent of 66?

18) 40 is what percent of 84?

19) 31 is what percent of 98?

20) 14 is what percent of 90?

Answers

1. **29.17%**
2. **23.26%**
3. **78.13%**
4. **57.14%**
5. **35.56%**
6. **48%**
7. **87.72%**
8. **47.73%**
9. **46.99%**
10. **41.94%**
11. **37.8%**
12. **89.47%**
13. **16.88%**
14. **58.33%**
15. **54.17%**
16. **96.3%**
17. **69.7%**
18. **47.62%**
19. **31.63%**
20. **15.56%**

1-10	95	90	85	80	75	70	65	60	55	50
11-20	45	40	35	30	25	20	15	10	5	0

Finding Percent of Number

Name:

Solve each problem. Round each answer to the nearest hundredth.

47.73%	78.13%	57.14%	23.26%
46.99%	37.8%	89.47%	41.94%
87.72%	35.56%	29.17%	48%

1) 28 is what percent of 96?

2) 10 is what percent of 43?

3) 25 is what percent of 32?

4) 16 is what percent of 28?

5) 16 is what percent of 45?

6) 36 is what percent of 75?

7) 50 is what percent of 57?

8) 21 is what percent of 44?

9) 39 is what percent of 83?

10) 26 is what percent of 62?

11) 31 is what percent of 82?

12) 34 is what percent of 38?

Answers

1. _____
2. _____
3. _____
4. _____
5. _____
6. _____
7. _____
8. _____
9. _____
10. _____
11. _____
12. _____

1-10	92	83	75	67	58	50	42	33	25	17
11-12	8	0								